© 2007 mathwarehouse.com

Exponential Growth

Online @ www.mathwarehouse.com/exponential-growth/graph-and-equation.php

Which option would you chose? (circle one)

Option 1:You can have $1000 a year for twenty years
Option 2: You can get $1 the first year, $2 the second, $4 the 3rd, doubling the amount each year for twenty years.

1) Determine how much you would gain at the end of 20 years for option 1 and for option 2.

2)

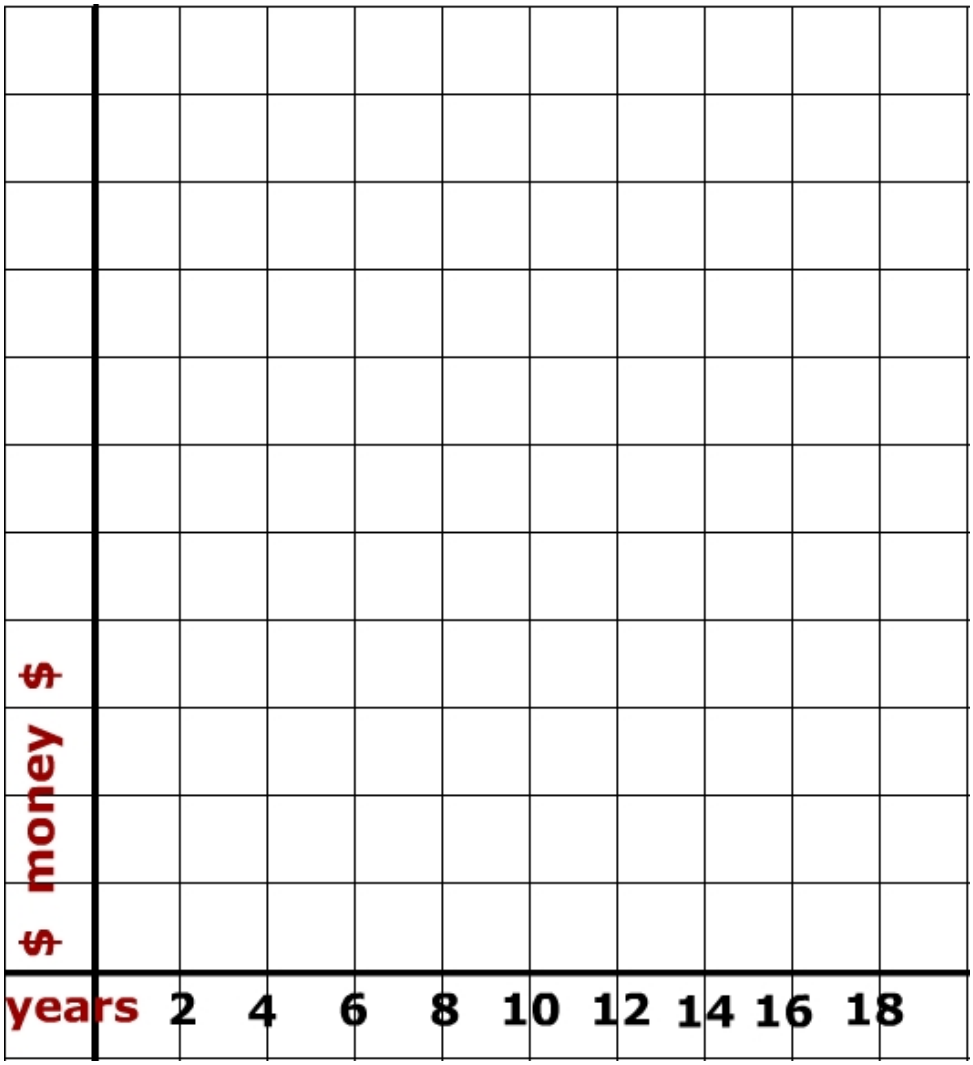

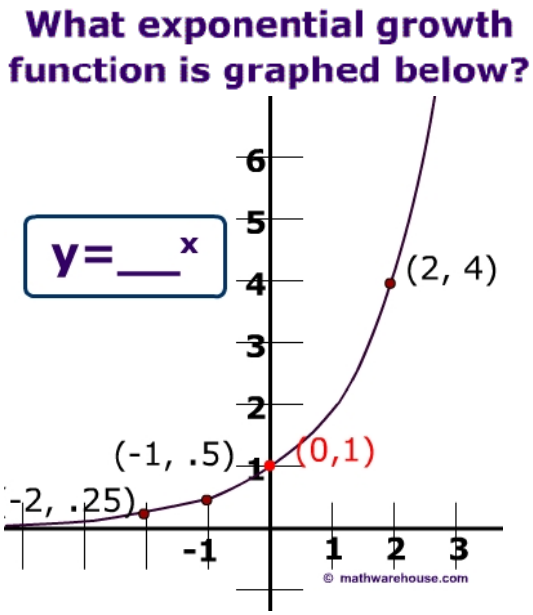

Graph both options to see which will give you more money.

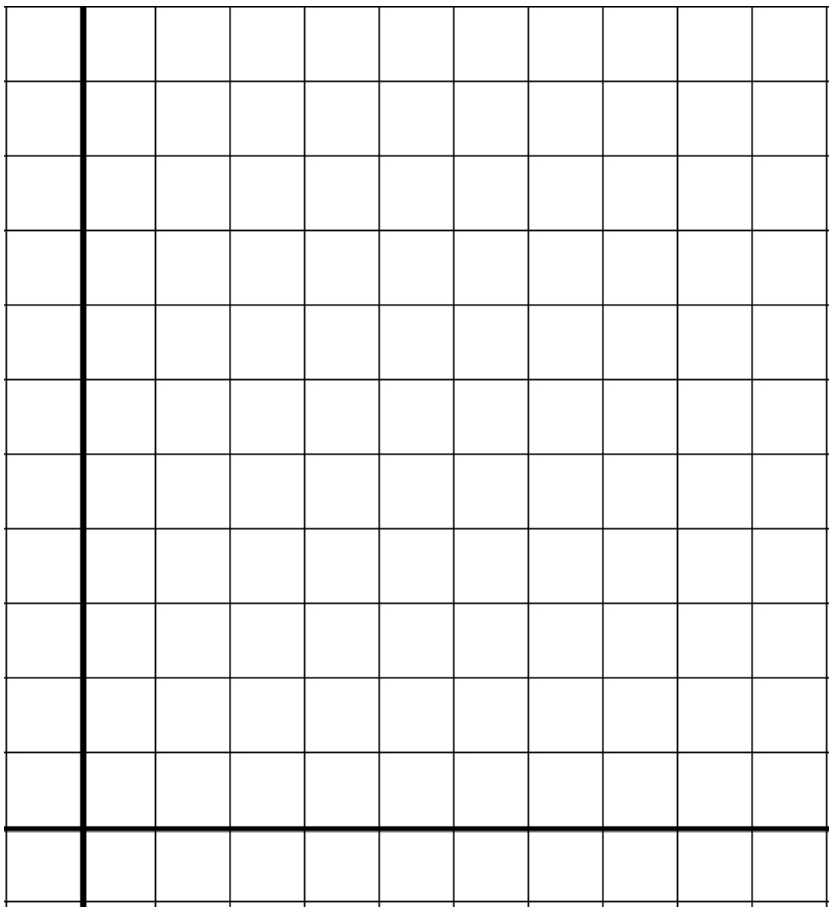

Using the Graph below. Draw the graphs of
$y = 4^x$ and $y = 5^x$

Part II

Graph

1)

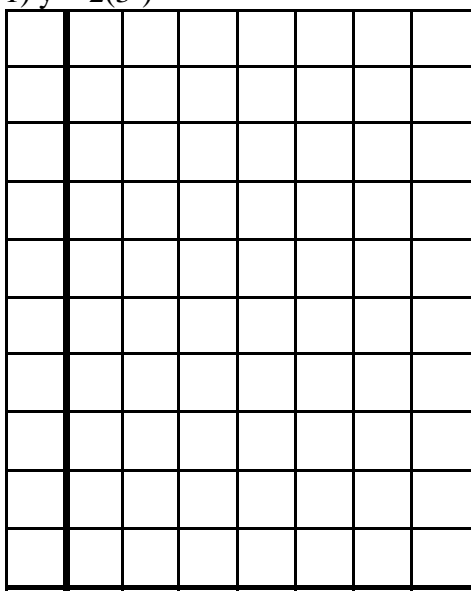

$y = 2(3^x)$

2)

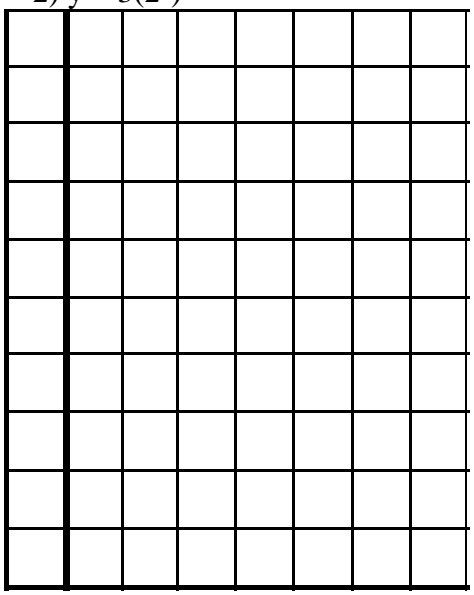

$y = 3(2^x)$

3)

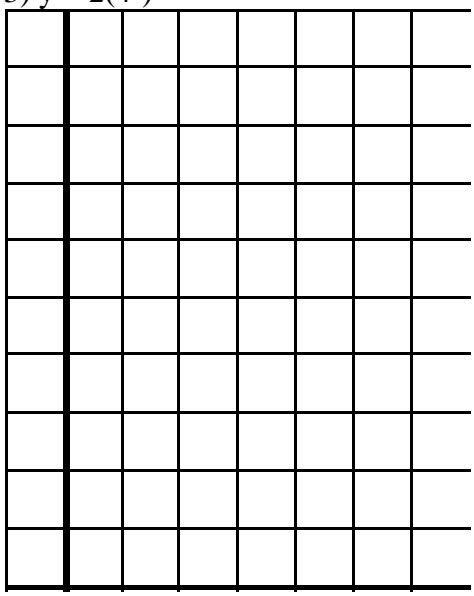

$y = 2(4^x)$

4)

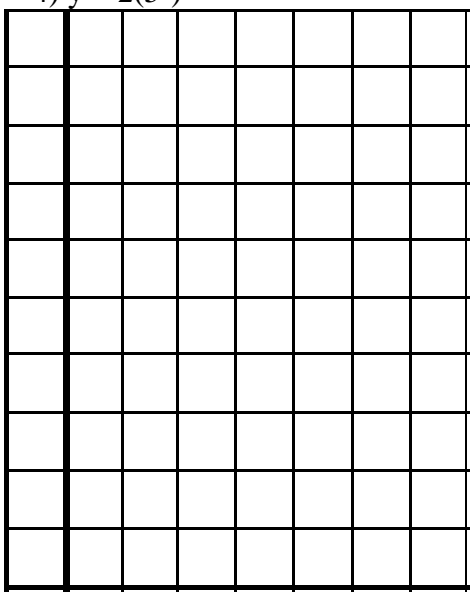

$y = 2(5^x)$

© 2007 www.mathwarehouse.com

© 2007 www.mathwarehouse.com All Rights Reserved Commercial Use Prohibited

TEACHERS: Feel free to make copies of this worksheet for the sole purpose of classroom use. ENJOY!!! (Redistribution in any other form is prohibited)